Congruent Shapes

Name:	Class:	Date:

Mark	/ 4	%

1)

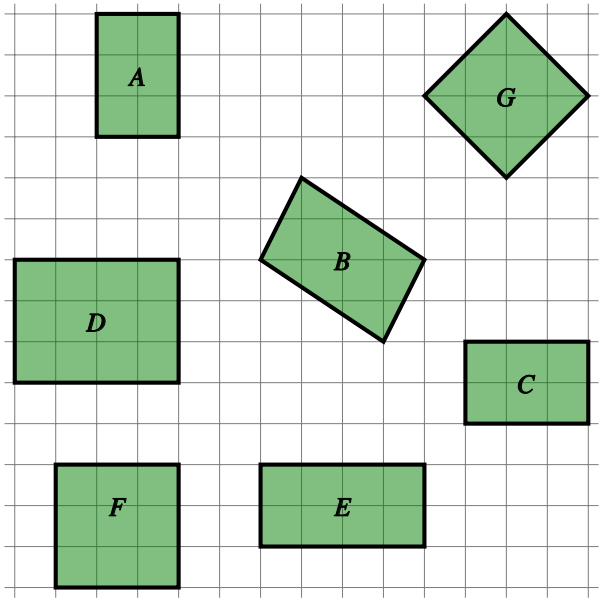

Write down the letters of a pair of congruent shapes from the grid below [1]

Copyright Mathster.com 2014. Licensed by Your School with permission to redistribute

2)

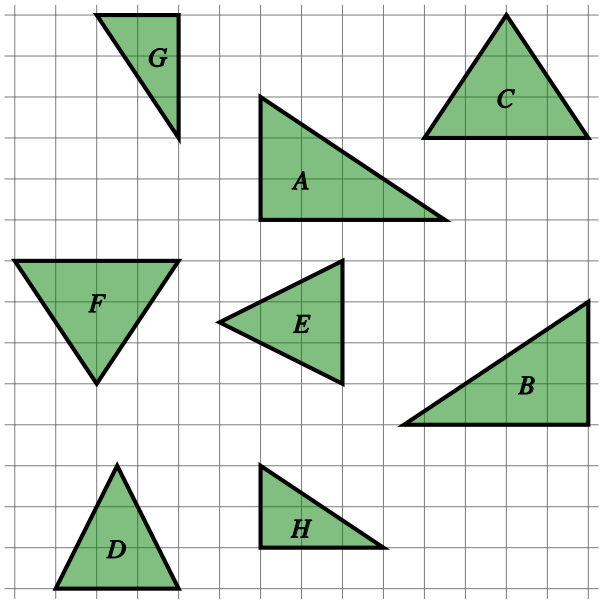

Identify **all** pairs of congruent shapes in the grid below [1]

3)

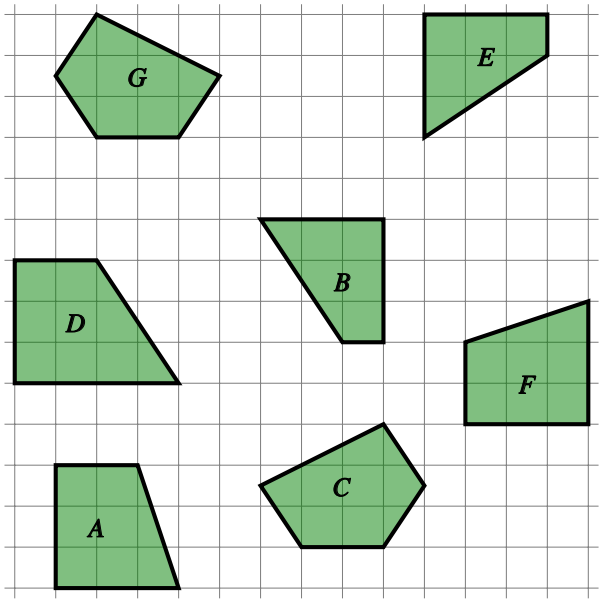

Identify the only shape which is not congruent to any other shape in the grid below [1]

Copyright Mathster.com 2014. Licensed by Your School with permission to redistribute

4)

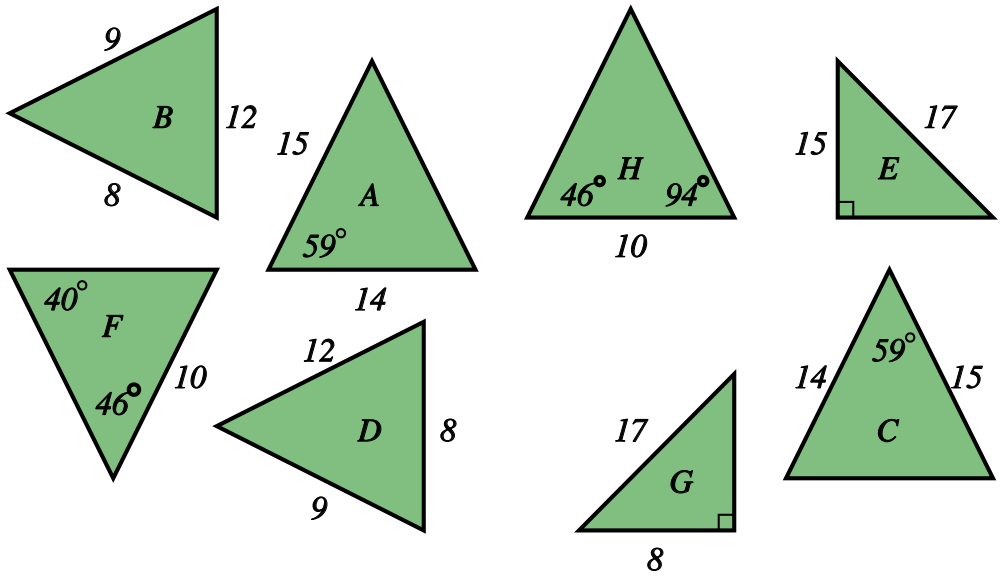

Identify **all** pairs of congruent triangles. Note that the diagram is not drawn to scale. [1]

Copyright Mathster.com 2014. Licensed by Your School with permission to redistribute

Solutions for the assessment Congruent Shapes

1) A and C

2) D and E, G and H, F and C, B and A

3) D

4) C and A, B and D, F and H, E and G

Copyright Mathster.com 2014. Licensed by Your School with permission to redistribute